Die Zahl 4 schreiben

1. Schreibe weiter:

4 • 4 • 4 •

4 • 4 • 4 •

4 • 4 • 4 •

2.

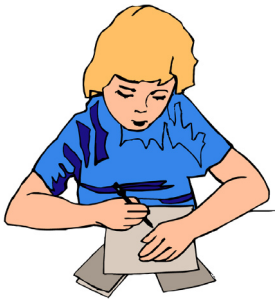

Nachbarn finden:

1	2		4
	2	3	
1			4
	3		1

	3	2	1
1	2		
	3		1
	3	2	

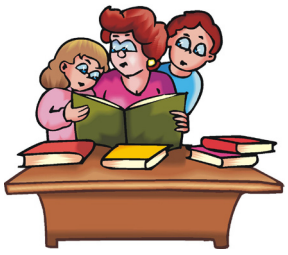

3.

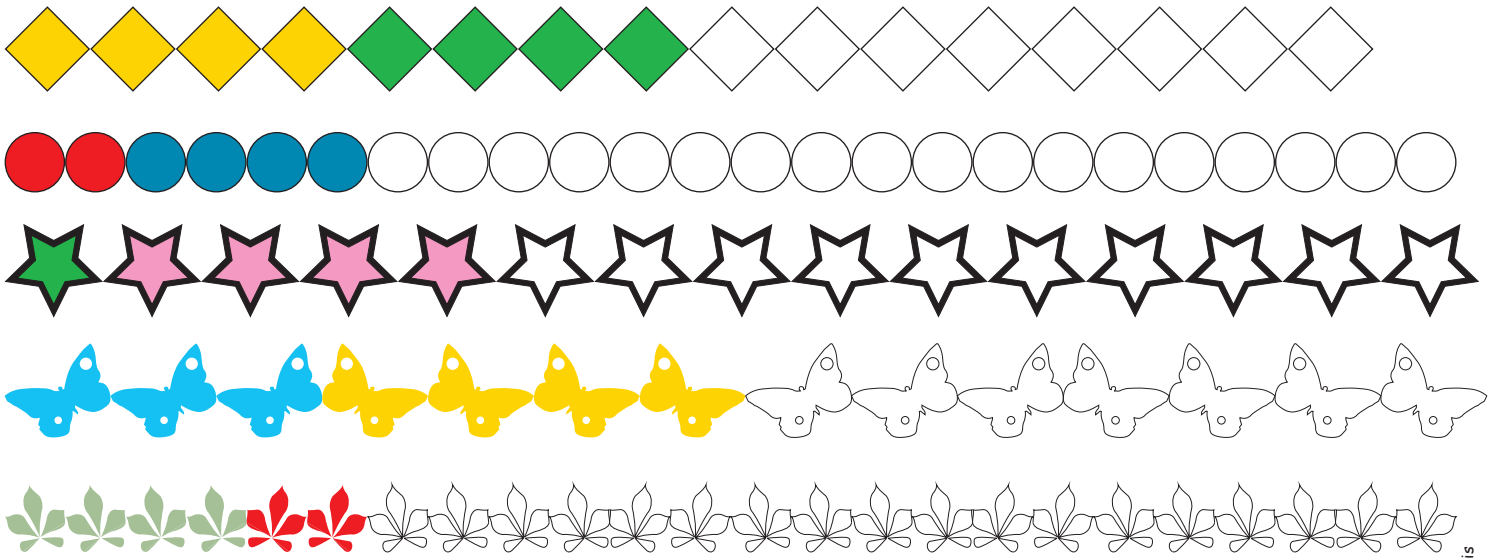

Vervollständige die Reihen:

JI © Aduis