Die Zahl 4 schreiben

1. Schreibe weiter:

4 . 4 . 4 . 4 . 4 . 4

4 . 4 . 4 . 4 . 4 . 4 . 4 . 4 . 4 . 4 . 4 . 4

4 . 4 . 4 . 4 . 4 . 4 . 4 . 4 . 4 . 4 . 4 . 4 . 4 . 4 . 4 . 4 . 4 . 4 . 4 . 4 . 4 . 4 . 4 . 4

2.

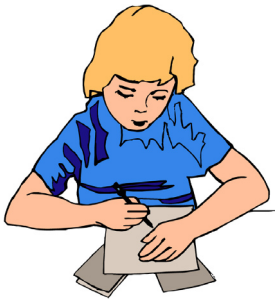

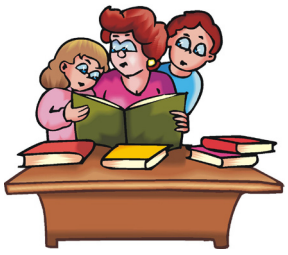

Nachbarn finden:

1 — 2 — 3 — 4

1 — 2 — 3 — 4

1 — 2 — 3 — 4

4 — 3 — 2 — 1

4 — 3 — 2 — 1

1 — 2 — 3 — 4

4 — 3 — 2 — 1

4 — 3 — 2 — 1

3.

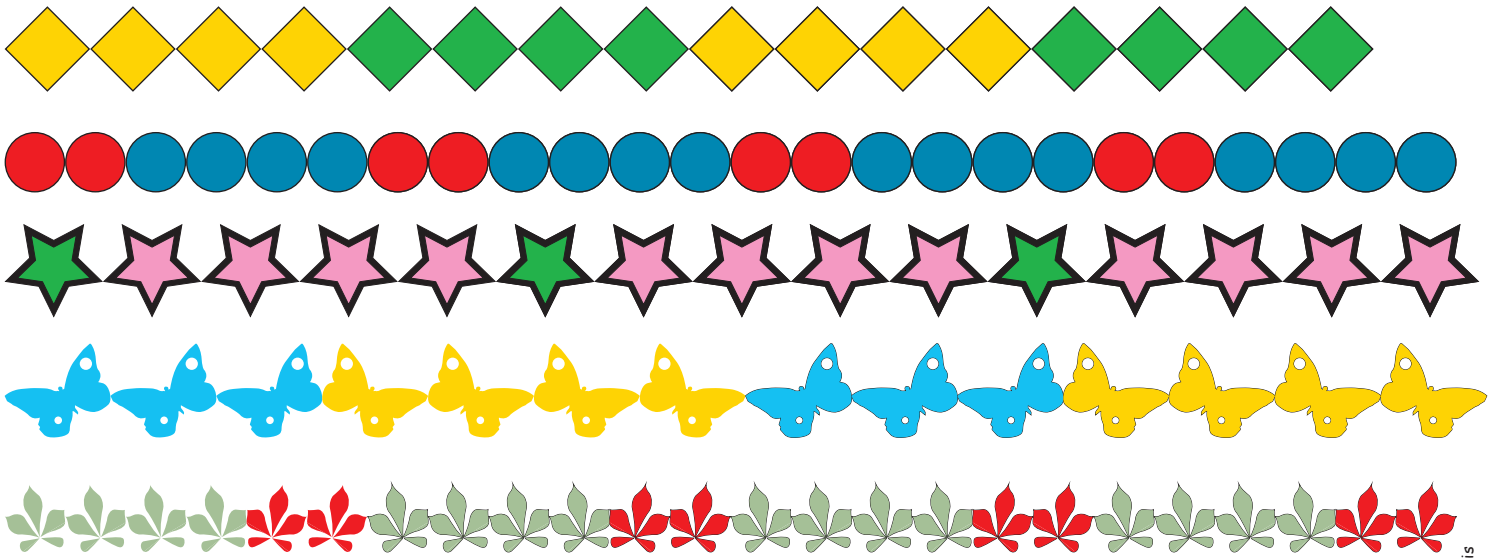

Vervollständige die Reihen:

JI © Aduis