What's the time?

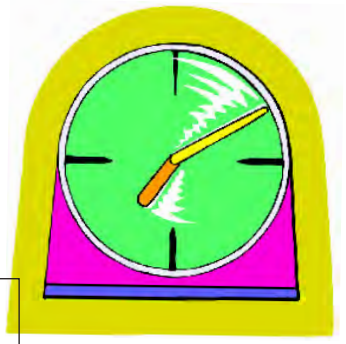

1

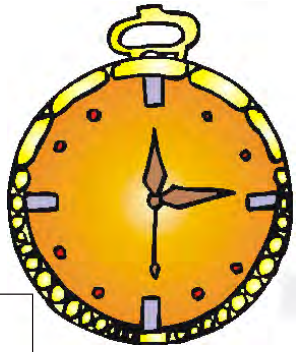

2

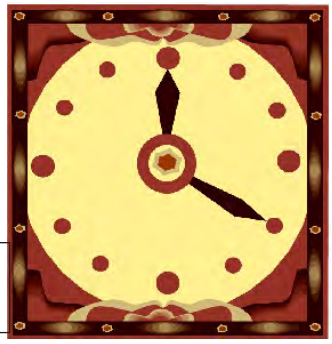

3

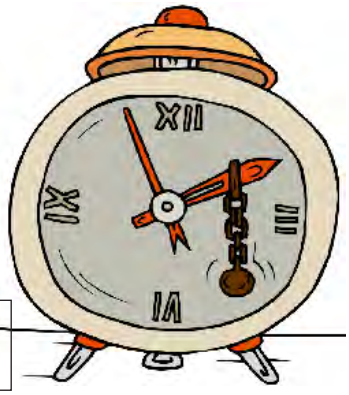

4

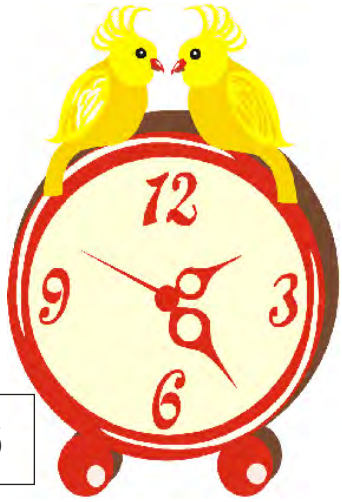

5

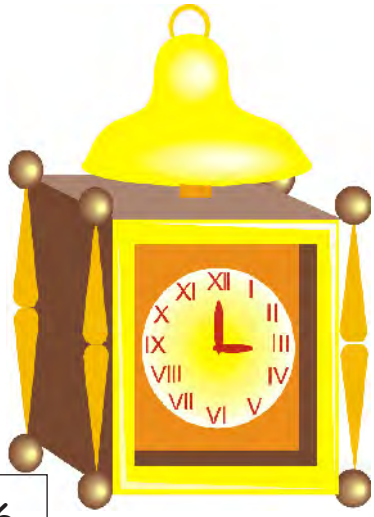

6

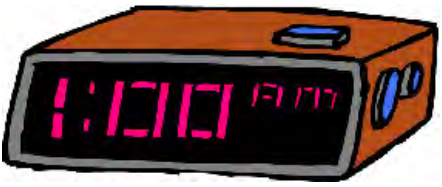

7

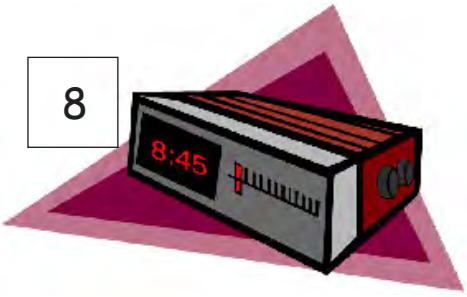

8

It's twenty past twelve. 3
It's ten past seven. 1
It's five to two. 4
It's half past one. 9
It's quarter to nine. 8
It's quarter past twelve. 2
It's one o'clock. 7
It's twenty-five past two. 5
It's three o'clock. 6

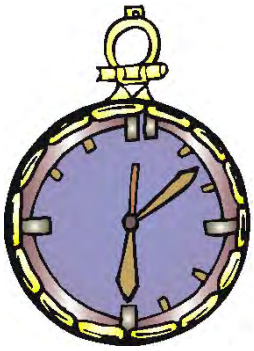

9

JI © Aduis