Partager en 2

1. Partage entre frère et soeur :

Claudine et Sébastien ont ramassé des marrons qu'ils veulent se partager. Chacun reçoit la même quantité.

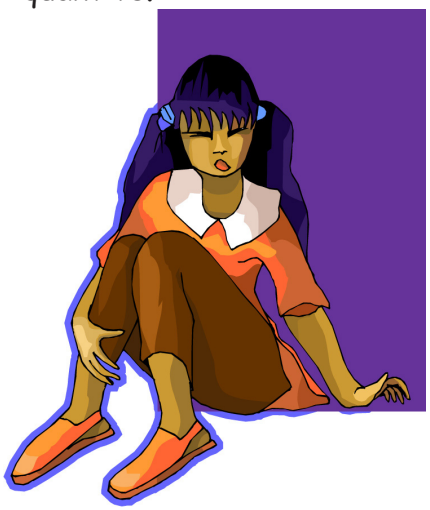

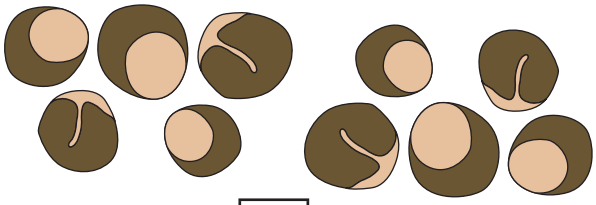

10

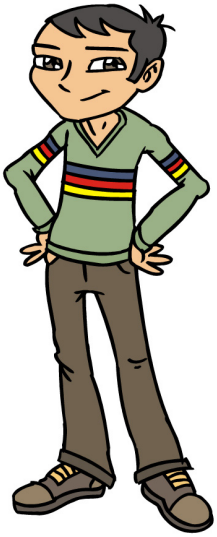

2.

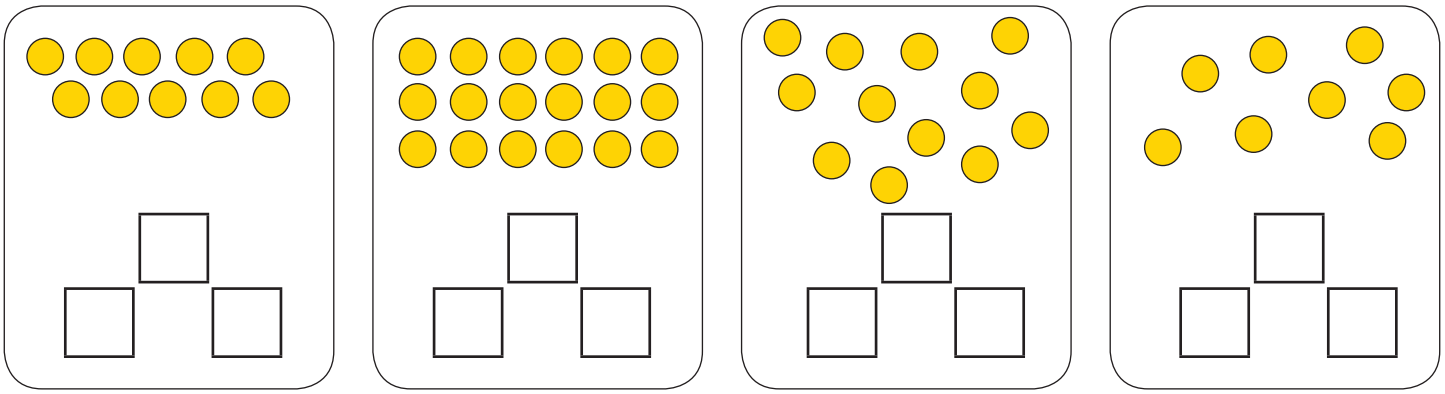

Partage les ronds en 2 parts égales :

3.

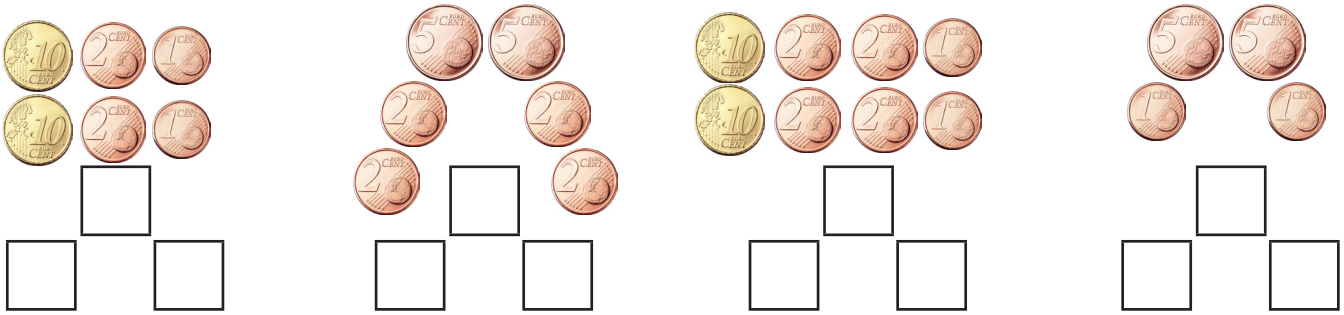

Divise les sommes d'argent :

4. Calcule mentalement :

Entier :	6			16	4		2		18	12		30			24
La moitié :		5	11			3		7			10		14	4	

JI © Aduis